UNIVERSITY OF CAMBRIDGE INTERNATIONAL EXAMINATIONS
General Certificate of Education Ordinary Level

| | |
|---|---|
| CANDIDATE NAME | |

| | | | | | | | | | | |
|---|---|---|---|---|---|---|---|---|---|---|
| CENTRE NUMBER | | | | | | CANDIDATE NUMBER | | | | |

* 0 4 5 8 1 1 5 3 2 7 *

**AGRICULTURE** **5038/01**

Paper 1 **May/June 2008**

**2 hours**

Candidates answer Section A on the Question Paper.

Additional Materials: Answer Booklet/Paper

**READ THESE INSTRUCTIONS FIRST**

Write your Centre number, candidate number and name on all the work you hand in.
Write in dark blue or black pen.
You may use a soft pencil for any diagrams or graphs.
Do not use staples, paper clips, highlighters, glue or correction fluid.
DO **NOT** WRITE IN ANY BARCODES.

**Section A**
Answer **all** questions.
Write your answers in the spaces provided on the Question Paper.
You are advised to spend no longer than 1 hour on Section A.
**Section B**
Answer any **three** questions.
Write your answers on the separate Answer Booklet/Paper provided.
Enter the numbers of the Section B questions you have answered in the grid below.

At the end of the examination, fasten all your work securely together.
The number of marks is given in brackets [ ] at the end of each question or part question.

| For Examiner's Use | |
|---|---|
| Section A | |
| Section B | |
| | |
| | |
| | |
| Total | |

This document consists of **12** printed pages.


© UCLES 2008

UNIVERSITY of CAMBRIDGE International Examinations

[Turn over

## Section A

Answer **all** the questions

For Examiner's Use

**1**

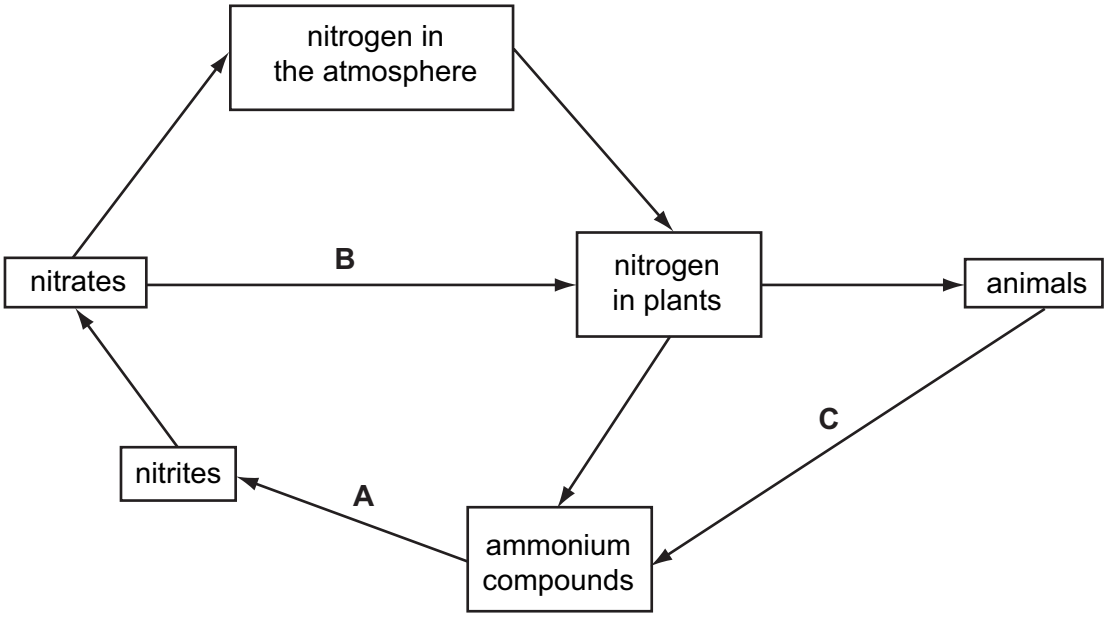

**Fig. 1.1**

**(a)** Fig. 1.1 shows part of the nitrogen cycle.

**(i)** What are the processes in the cycle at **A**, **B** and **C**?

**A** .....

**B** .....

**C** ..... [3]

**(ii)** Describe the part played by leguminous plants (such as beans and peas) in the nitrogen cycle.

.....

.....

.....

..... [3]

**(b)** Nitrates dissolve easily in water.
Explain why sandy soils often lack nitrates.

*For Examiner's Use*

.....

.....

..... [2]

**[Total: 8]**

For Examiner's Use

**2**

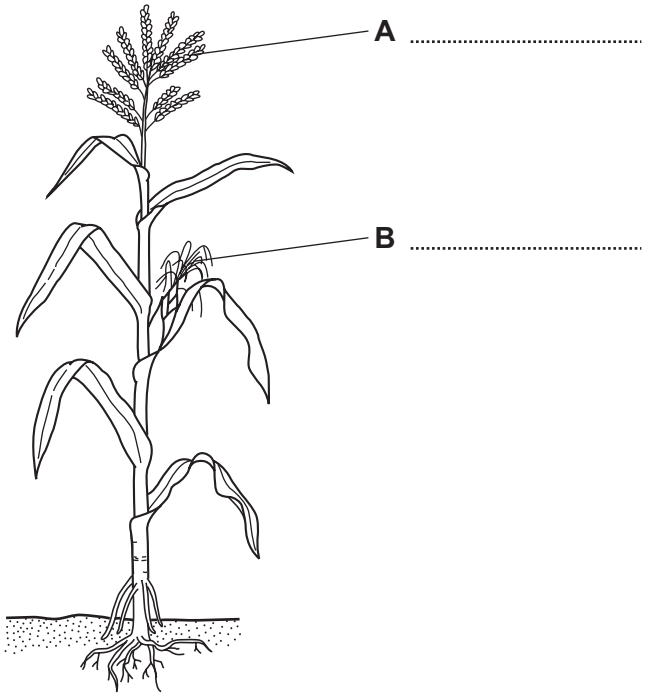

**Fig. 2.1**

**(a)** Fig. 2.1 shows a maize plant.

**(i)** On Fig. 2.1, write the names of parts **A** and **B**. [1]

**(ii)** State the functions of parts **A** and **B**.

**A** .....

**B** ..... [2]

**(b)**

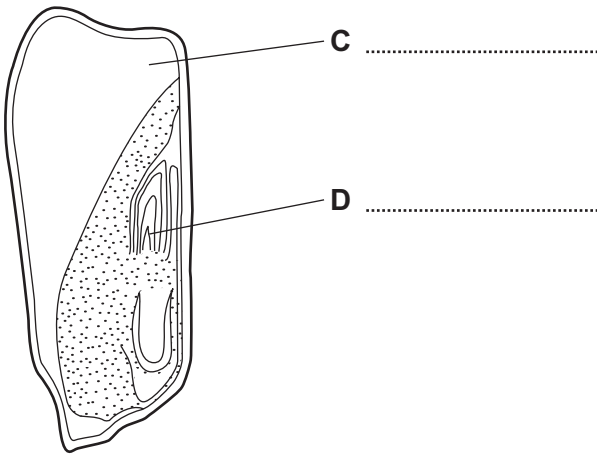

**Fig. 2.2**

Fig. 2.2 is a cross-section through a maize grain.

**(i)** On Fig. 2.2, write the names of parts **C** and **D**. [2]

**(ii)** List **three** conditions needed for germination of a maize grain.

*For Examiner's Use*

**1** .....

**2** .....

**3** ..... [3]

**[Total: 8]**

For Examiner's Use

**3**

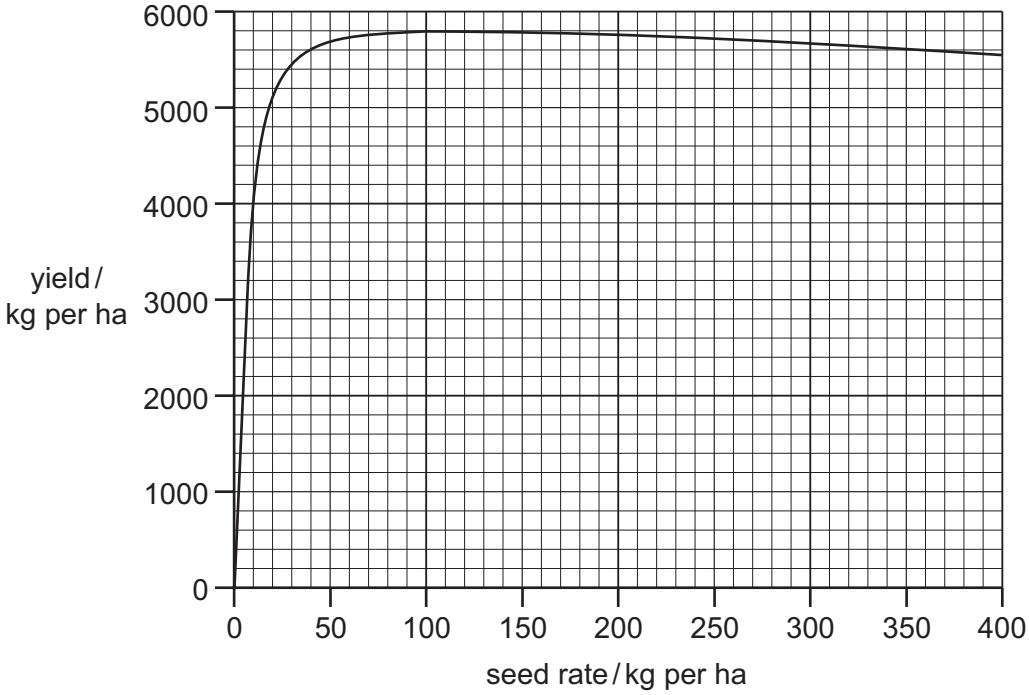

**Fig. 3.1**

Fig. 3.1 shows the yield of a cereal crop for different seed rates.

**(a)** **(i)** What is the yield when the seed rate is 50 kg per ha?

..... [1]

**(ii)** The yield is highest at seed rates between 100 kg per hectare and 150 kg per hectare.

Give **one** reason why a farmer would choose to sow seed at 100 kg per hectare rather than 150 kg per hectare.

.....

..... [1]

**(iii)** Suggest **two** reasons why the yield decreases at seed rates above 150 kg per hectare.

**1** .....

.....

**2** .....

..... [2]

For Examiner's Use

**(b)** For the same yield, sowing by broadcasting needs a higher seed rate than when sowing with a seed drill.

Suggest **two** reasons for this.

**1** .....

.....

**2** .....

..... [2]

**[Total: 6]**

**4** **(a)** State **three** reasons why an insecticide should **not** be sprayed on crops in windy conditions.

**1** .....

**2** .....

**3** ..... [3]

**(b)** Apart from avoiding windy conditions, state **three** other precautions that should be taken by the operator when insecticides are used.

**1** .....

**2** .....

**3** ..... [3]

**(c)** **(i)** Describe **one** method of controlling insect pests on crops, other than using chemicals.

..... [1]

**(ii)** Suggest **two** reasons why a farmer might decide not to use chemical control for insect pests.

**1** .....

**2** ..... [2]

**[Total: 9]**

For Examiner's Use

**5** **(a)** The dominant allele, **B**, gives a black coat in cattle. The recessive allele, **b**, gives a red coat in cattle. A black bull is mated with a herd of red cows. Calves are produced in the following ratio:

black calves : red calves
1 : 1

**(i)** Give the genotype of:

the black bull .....

the red cows ..... [2]

**(ii)** Draw a genetic diagram to explain your answer.

[2]

**(b)** Table 5.1 shows differences in uses and products from cattle kept 100 years ago and cattle kept now.

**Table 5.1**

| Cattle kept 100 years ago | Cattle kept now |
|---|---|
| cattle kept mainly as draught animals | cattle kept to produce meat or milk |
| low milk yield | high milk yield |
| poor quality meat | high quality meat |

**(i)** Suggest **two** ways in which breeds of cattle could have been improved over the last 100 years, to give better meat and milk production.

**1** .....

**2** ..... [2]

For Examiner's Use

**(ii)** Apart from breeding, suggest **one other** reason that production in cattle has improved.

.....

..... [1]

**[Total: 7]**

**6**

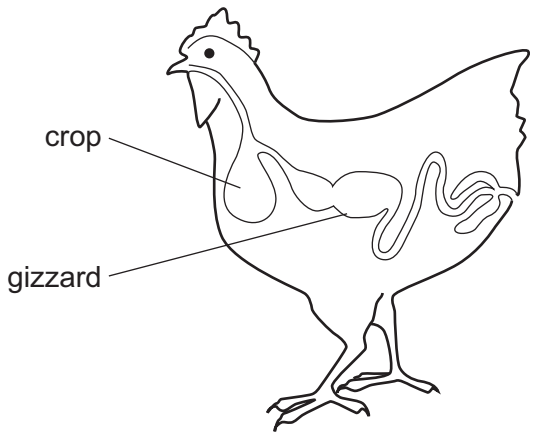

**Fig. 6.1**

Fig 6.1 shows the digestive system of a chicken.

**(a) (i)** State the functions of the crop and the gizzard.

crop .....

gizzard ..... [2]

**(ii)** Describe how the gizzard carries out its function.

.....

..... [2]

For Examiner's Use

**(b)**

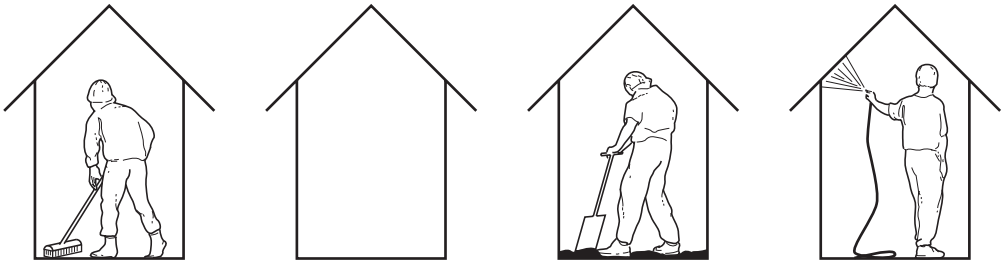

A chicken house is to be re-stocked with a new flock of chickens. Fig. 6.2 shows tasks in cleaning out the chicken house before bringing in the new flock.

clean all surfaces | leave empty for 14 days | remove dung | apply a disinfectant

**Fig. 6.2**

**(i)** The tasks in Fig. 6.2 are not shown in the correct order.
List the tasks in the order in which they should be carried out.

**1** .....

**2** .....

**3** .....

**4** ..... [2]

**(ii)** Explain the reasons for:

applying a disinfectant, .....

.....

leaving empty for 14 days. .....

..... [2]

**[Total: 8]**

For Examiner's Use

**7**

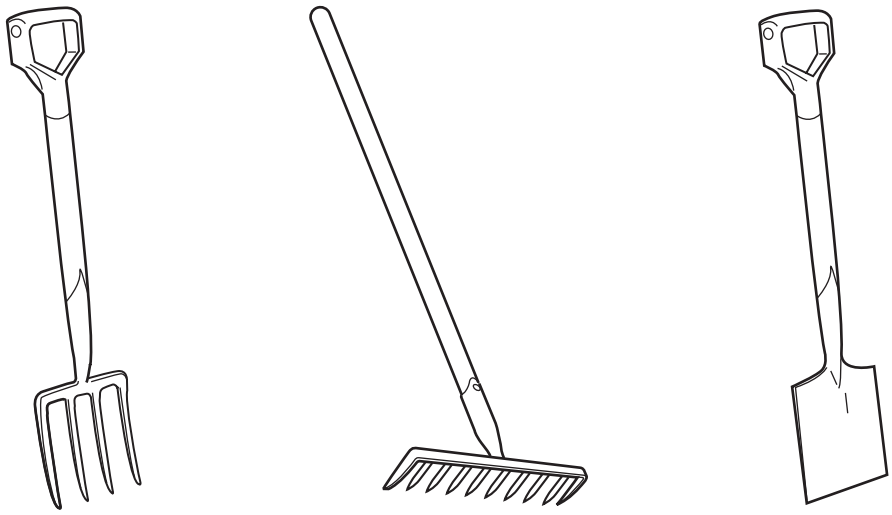

Fig. 7.1 shows three tools that can be used to prepare a seed bed in an uncultivated vegetable garden.

**A** **B** **C**

**Fig. 7.1**

**(a)** **(i)** What is the order in which the tools are used to prepare a seed bed?

**1** ..... **2** ..... **3** ..... [1]

**(ii)** State the function of each tool in preparing the seed bed.

**A** .....

**B** .....

**C** ..... [3]

**(b)** Describe how you would look after these tools to keep them in good condition.

.....

.....

.....

.....

.....

..... [5]

**[Total: 9]**

## Section B

Answer any **three** questions.
Write your answers on the separate paper provided.

**8** **(a)** For a **named** ruminant, describe signs that can indicate ill health in the animal. [6]

**(b)** Explain how suitable housing and living conditions can help to prevent the outbreak of disease in farm livestock. [9]

**9** **(a)** Describe treatments that can be used to improve the quality of pastures on grazing land. [5]

**(b)** Describe how fences can be used to improve the productivity of land used for grazing. [7]

**(c)** Suggest ways in which fencing and improving grazing land can increase returns for a farmer. [3]

**10** Describe, **in detail**, the four-stroke cycle in a petrol engine. In your description, include:

**(i)** the names of the strokes,
**(ii)** the positions of the valves,
**(iii)** the direction of movement in the piston.

You may use diagrams to make your answer clearer. [15]

**11** **(a)** A small farm is far from the nearest town or city. Suggest reasons why the farmer might decide that mixed farming will be more beneficial than monoculture in this situation. [8]

**(b)** Outline the factors that a farmer will consider when deciding on the type of enterprise his farm is best suited to. [7]

**12** **(a)** Describe the ways in which different types of weeds are spread. [7]

**(b)** Describe the ways in which weeds can be controlled. [8]

Permission to reproduce items where third-party owned material protected by copyright is included has been sought and cleared where possible. Every reasonable effort has been made by the publisher (UCLES) to trace copyright holders, but if any items requiring clearance have unwittingly been included, the publisher will be pleased to make amends at the earliest possible opportunity.

University of Cambridge International Examinations is part of the Cambridge Assessment Group. Cambridge Assessment is the brand name of University of Cambridge Local Examinations Syndicate (UCLES), which is itself a department of the University of Cambridge.

© UCLES 2008